Robot 10 More 10 Less

Name: _____

Work out 10 more and 10 less than the robot's number.

15

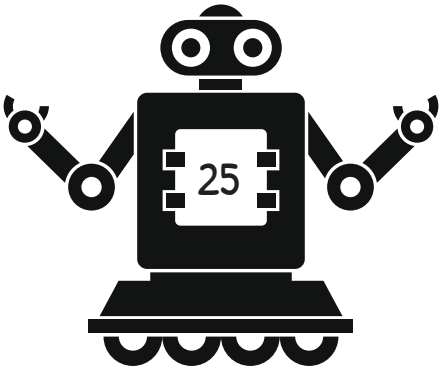

35

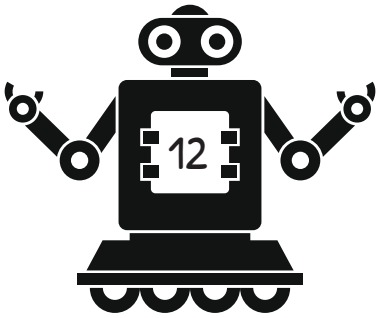

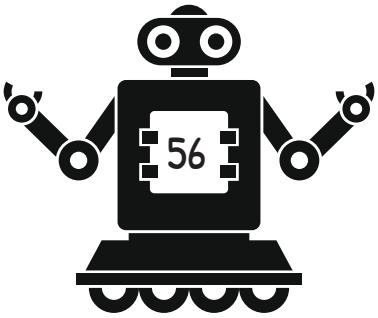

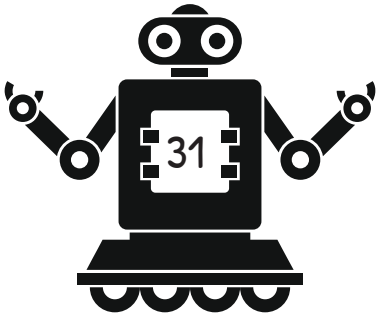

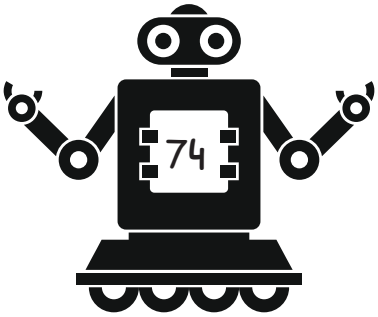

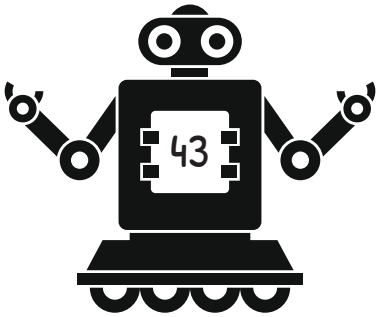

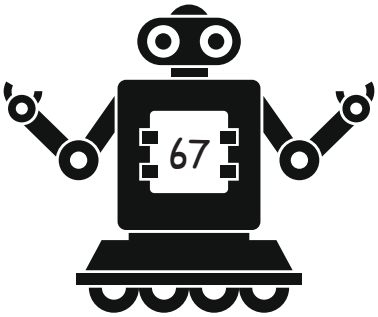

Robot 10 More 10 Less

Name: _____

Find 10 more or 10 less to work out the missing numbers.

15 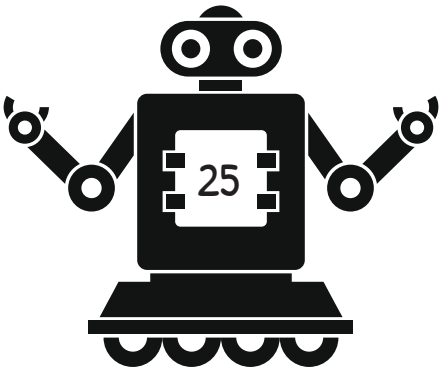

35

3 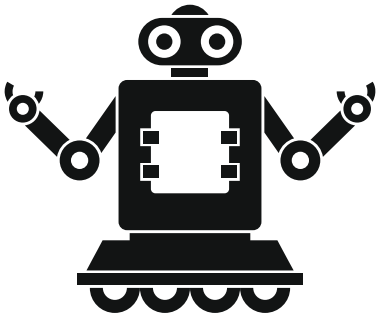 ☐

☐ 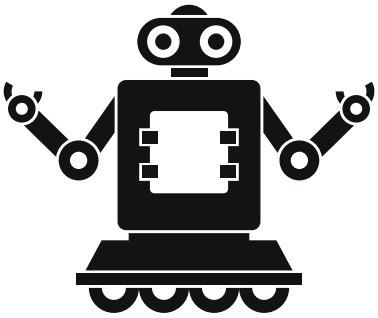 96

☐ 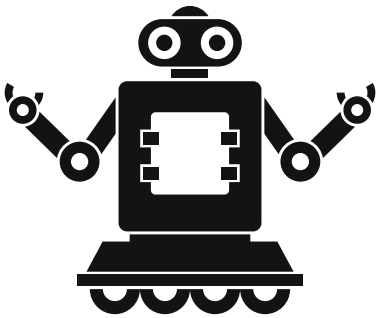 88

25 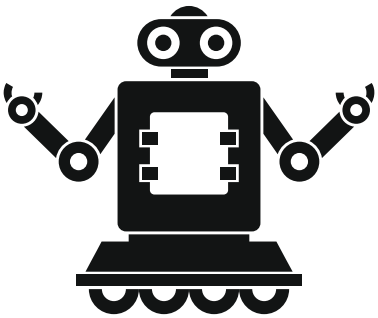 ☐

19 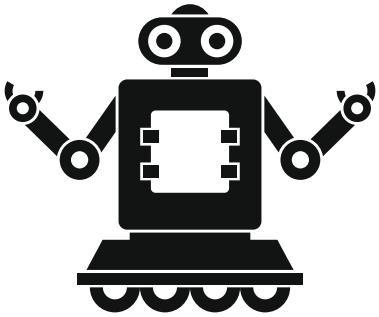 ☐

☐ 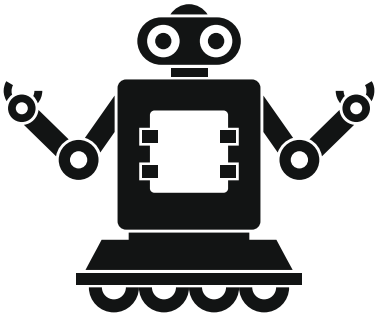 50

Robot 10 More 10 Less

Name: _____

Create your own robot machines.
Find 10 more or 10 less than your robot's number.

15

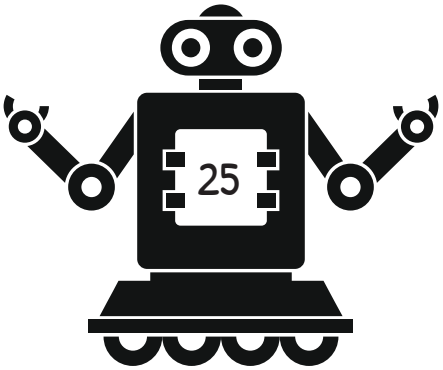

35

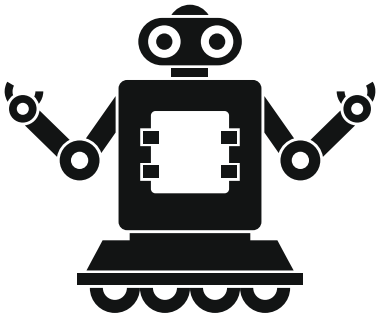

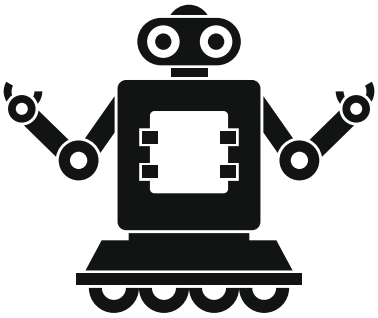

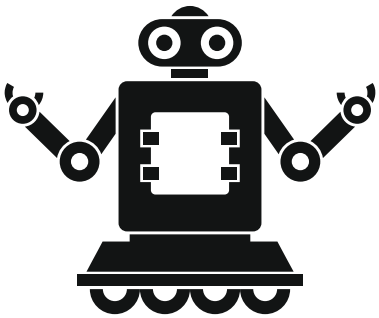

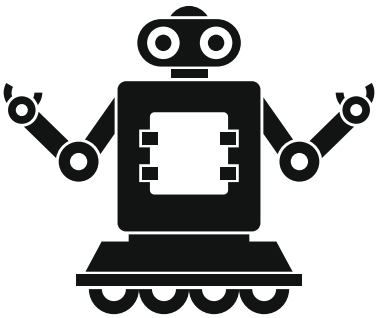

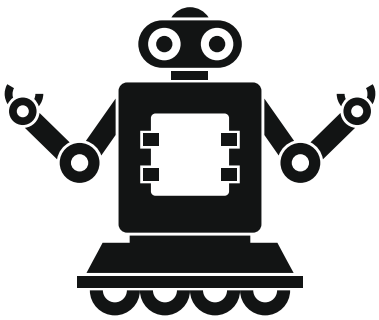

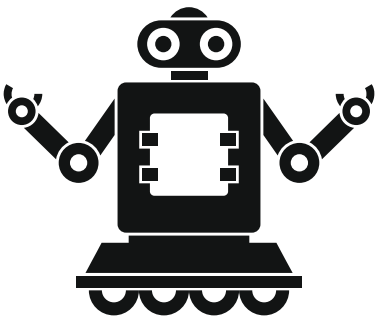